Karta pracy nr 1

Pokoloruj czarne pola szachowe.

	a	b	c	d	e	f	g	h	
8									8
7									7
6									6
5									5
4									4
3									3
2									2
1									1
	a	b	c	d	e	f	g	h	

AUTORZY: Urszula Woźniak; (fot. szachownica) darsi/Shutterstock.com, (fot. szachy) valeriya_sh/Shutterstock.com

© Copyright by Wydawnictwa Szkolne i Pedagogiczne

Karta pracy nr 2

Pokoloruj czerwoną kredką wskazane pola na kolejnych szachownicach. Z liter powstałych na każdej szachownicy odczytaj hasło.

- c2, c3, c4, c5, c6, c7, d7, e7, e6, e5, d5

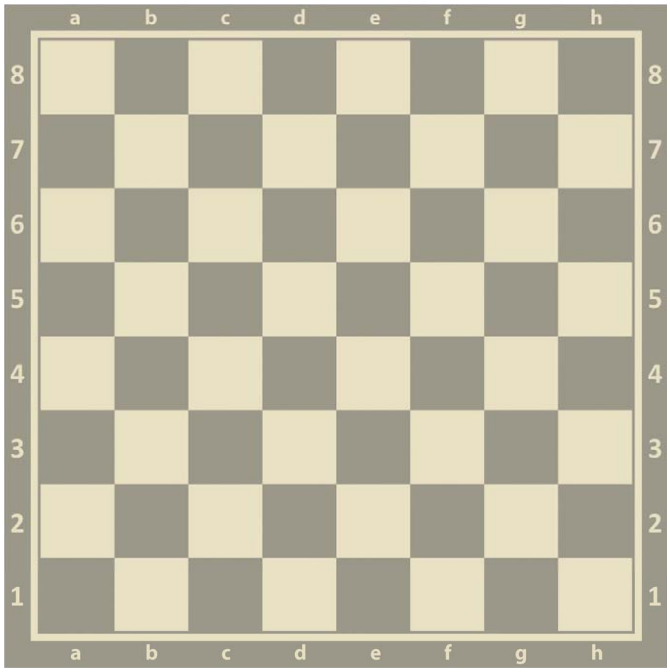

- c7, c6, c5, c4, c3, c2, d2, e2, e3, e4, e5, e6, e7, d7

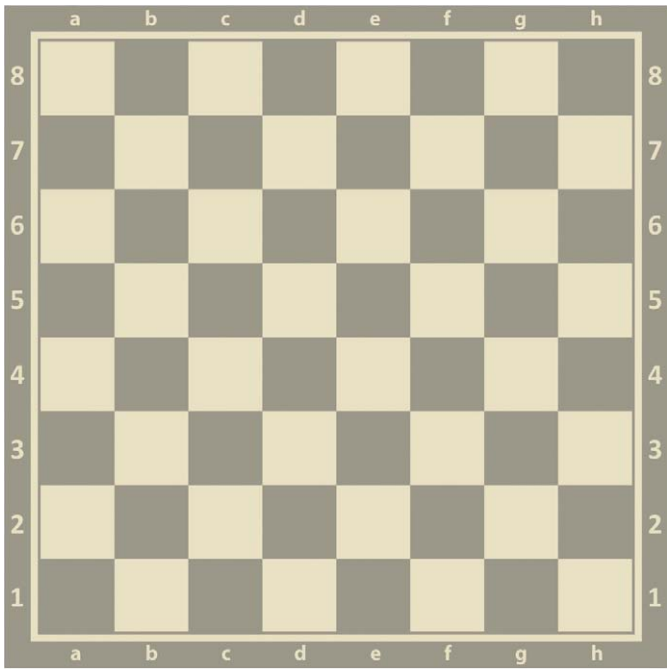

AUTORZY: Urszula Woźniak; (fot. szachownica) darsi/Shutterstock.com, (fot. szachy) valeriya_sh/Shutterstock.com

© Copyright by Wydawnictwa Szkolne i Pedagogiczne

- e2, d2, c2, c3, c4, c5, c6, c7

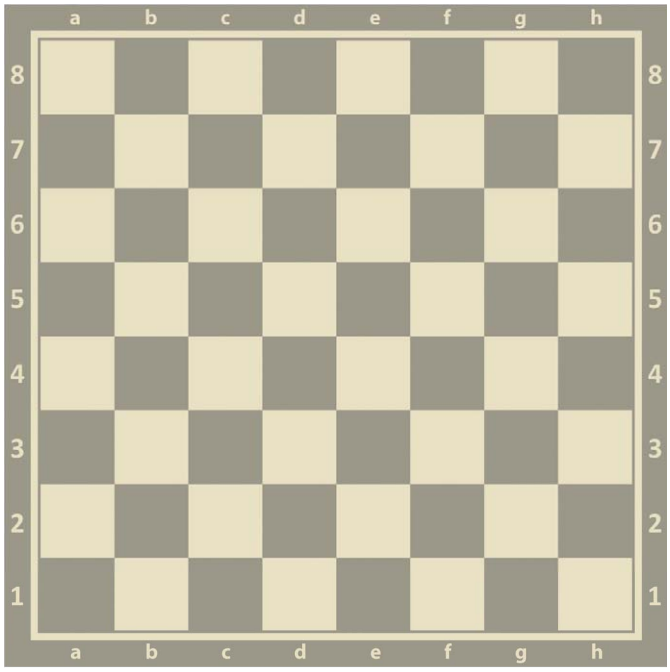

- d4, d7, e2, e3, e4, e5, e6, e7, c2, c3, c4, c5, c6, c7

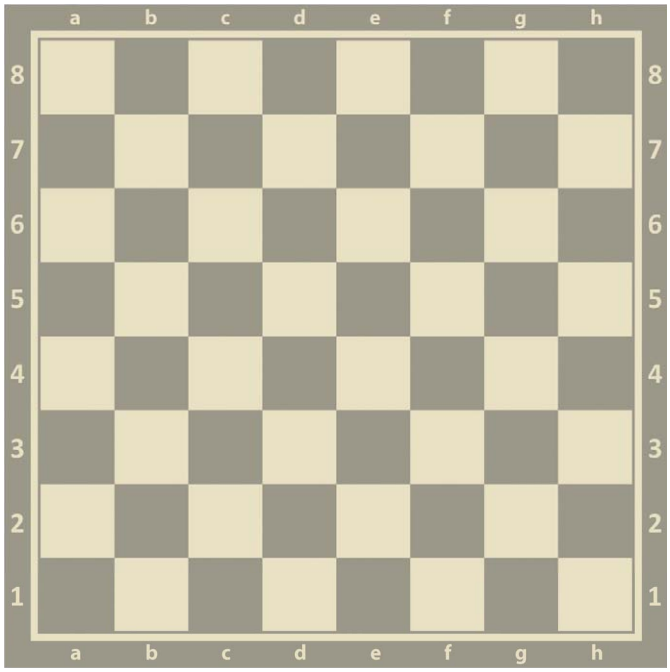

AUTORZY: Urszula Woźniak; (fot. szachownica) darsi/Shutterstock.com, (fot. szachy) valeriya_sh/Shutterstock.com

© Copyright by Wydawnictwa Szkolne i Pedagogiczne

Karta pracy nr 3

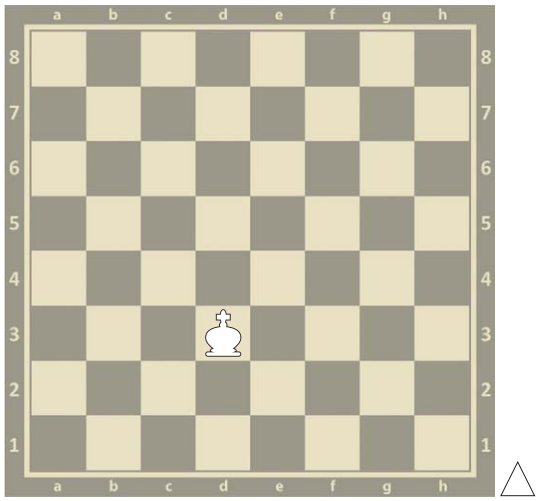

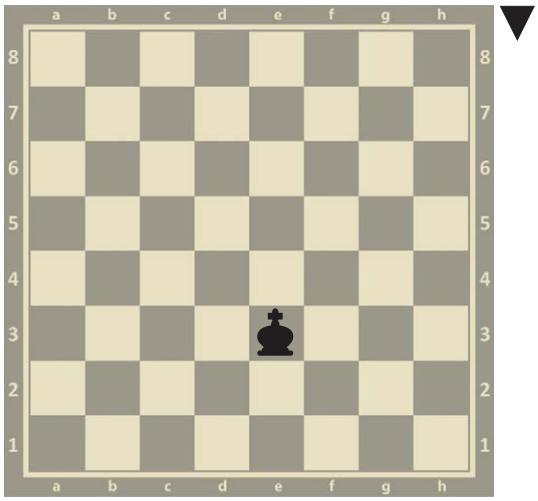

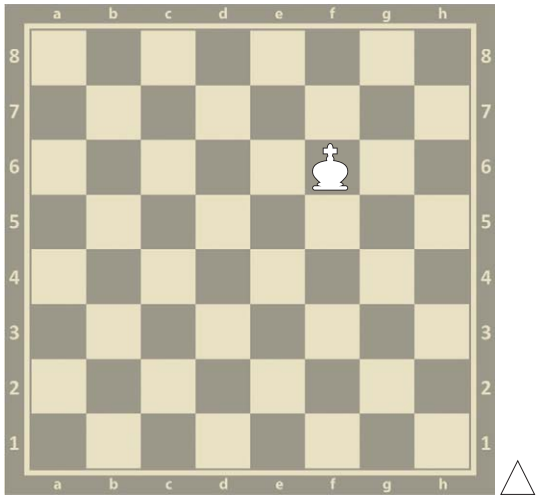

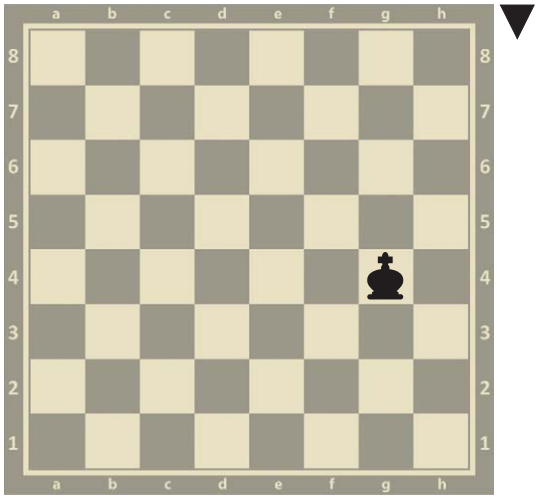

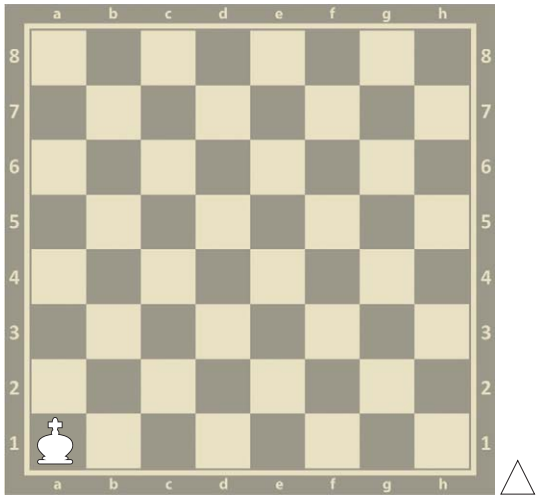

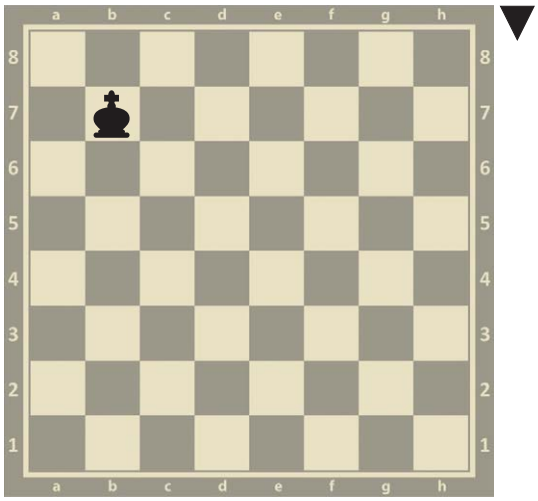

Zaznacz strzałkami wszystkie możliwe ruchy królów.

AUTORZY: Urszula Woźniak; (fot. szachownica) darsi/Shutterstock.com, (fot. szachy) valeriya_sh/Shutterstock.com

© Copyright by Wydawnictwa Szkolne i Pedagogiczne

Karta pracy nr 4

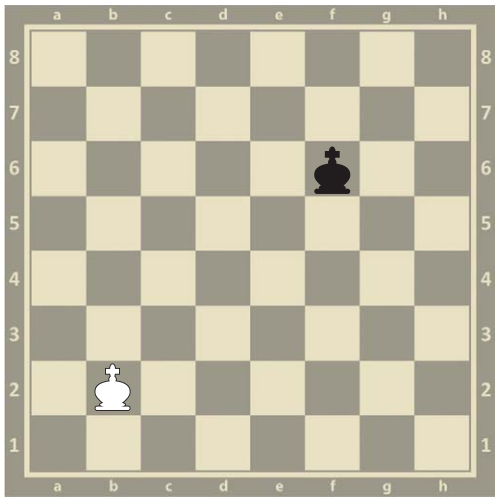

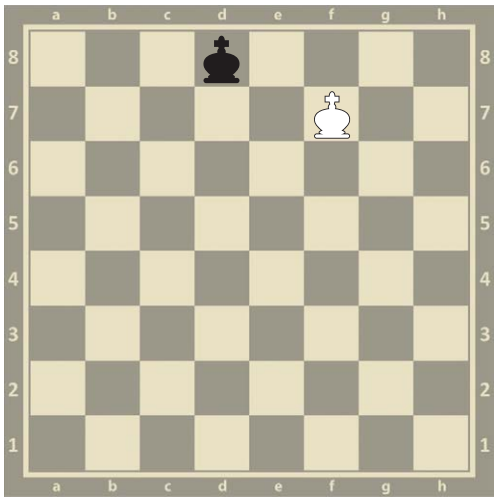

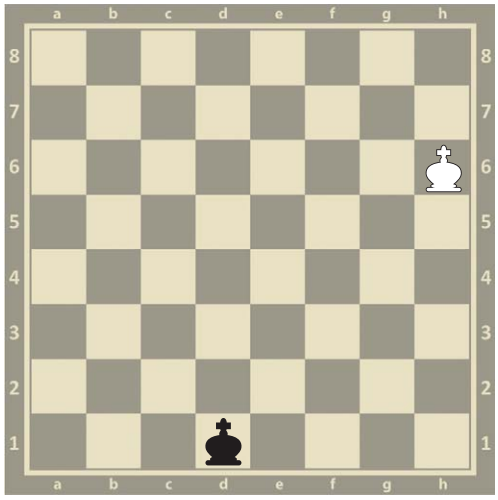

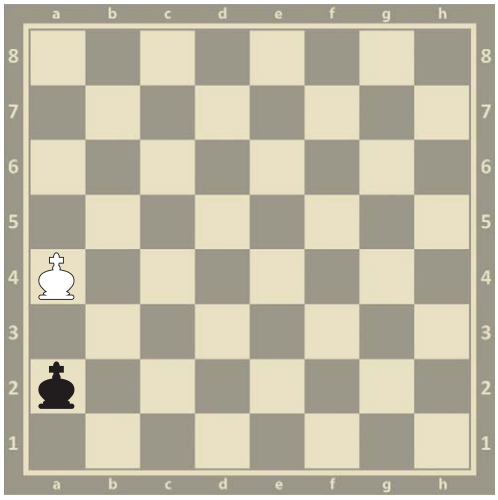

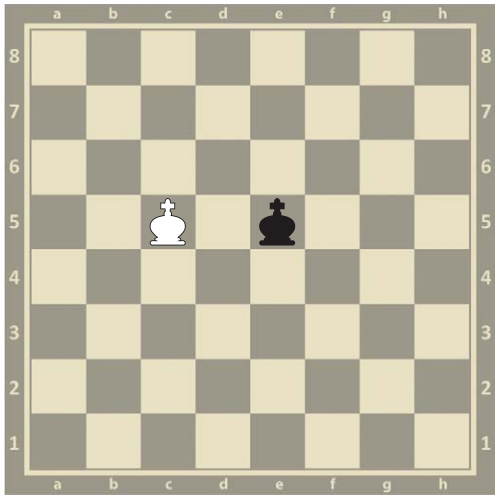

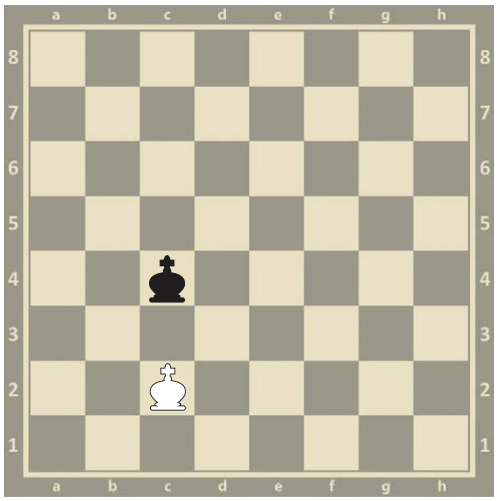

Zaznacz strzałkami wszystkie możliwe ruchy obu królów. Pamiętaj o odstępie między królami.

AUTORZY: Urszula Woźniak; (fot. szachownica) darsi/Shutterstock.com, (fot. szachy) valeriya_sh/Shutterstock.com

© Copyright by Wydawnictwa Szkolne i Pedagogiczne

Karta pracy nr 5

Pokoloruj na szachownicach wskazane linie pionowe.

linia c

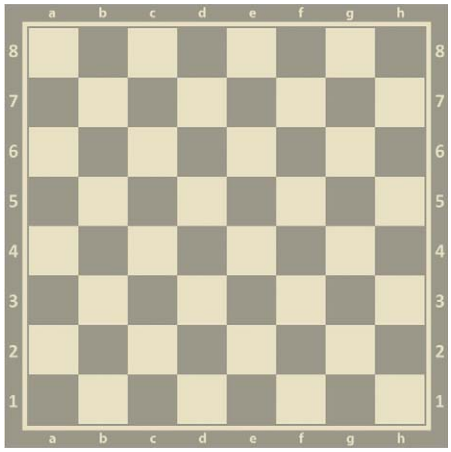

linia a

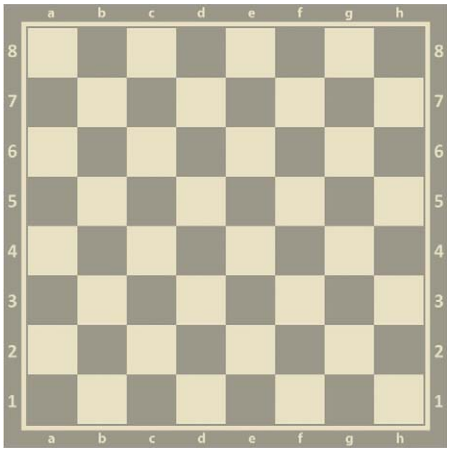

linia g

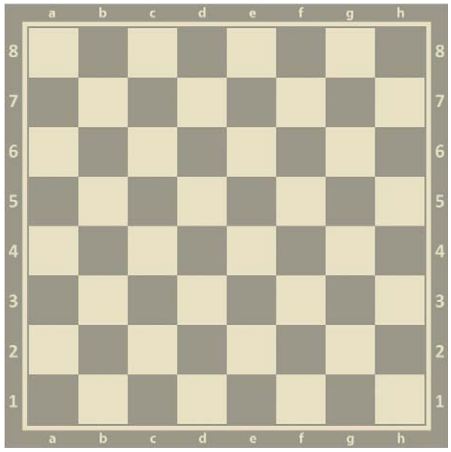

linia h

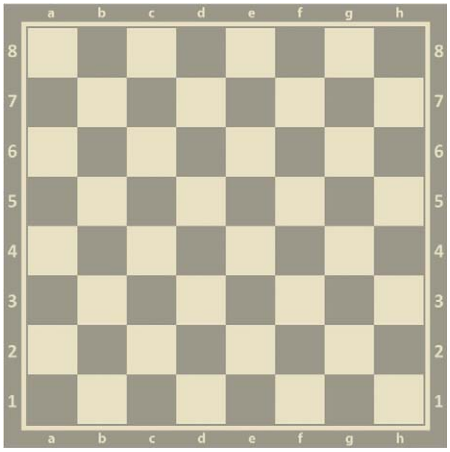

linia e

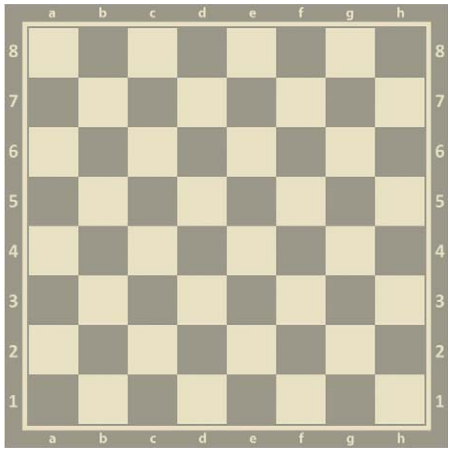

linia d

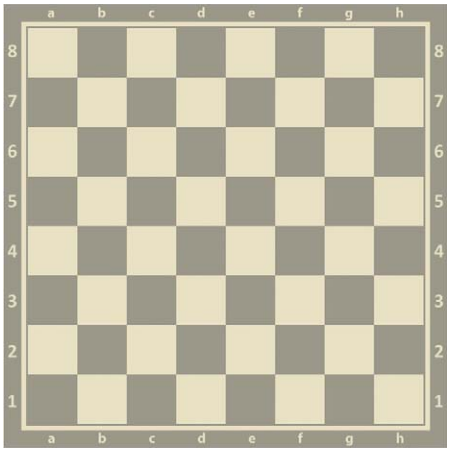

AUTORZY: Urszula Woźniak; (fot. szachownica) darsi/Shutterstock.com, (fot. szachy) valeriya_sh/Shutterstock.com

© Copyright by Wydawnictwa Szkolne i Pedagogiczne

Karta pracy nr 6

Pokoloruj na szachownicach wskazane linie poziome (rzędy).

linia 3

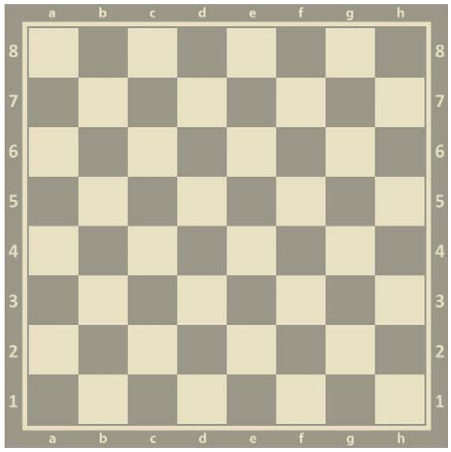

linia 8

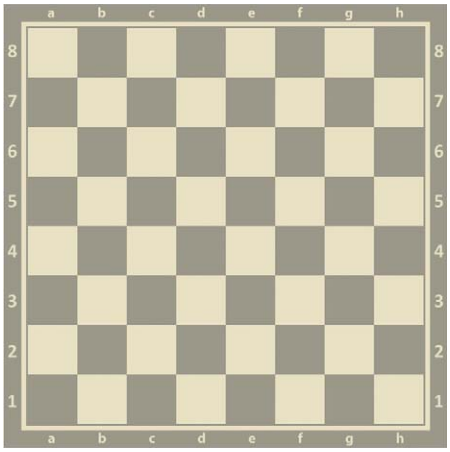

linia 5

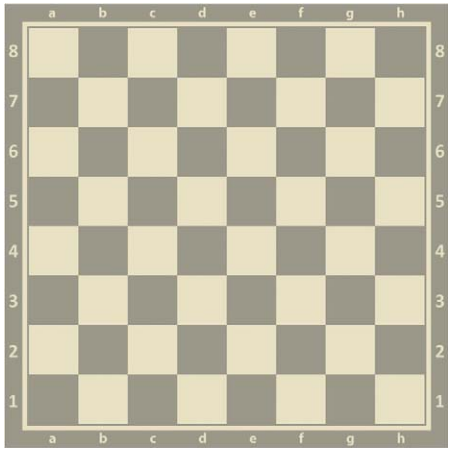

linia 2

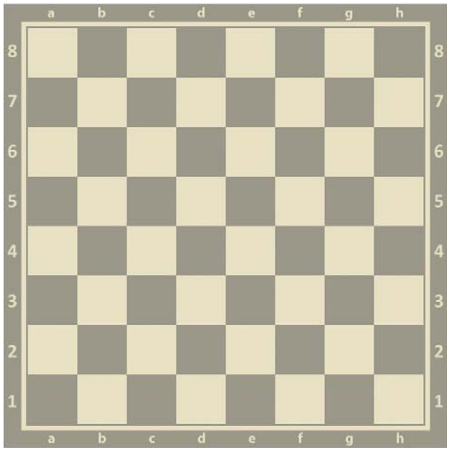

linia 4

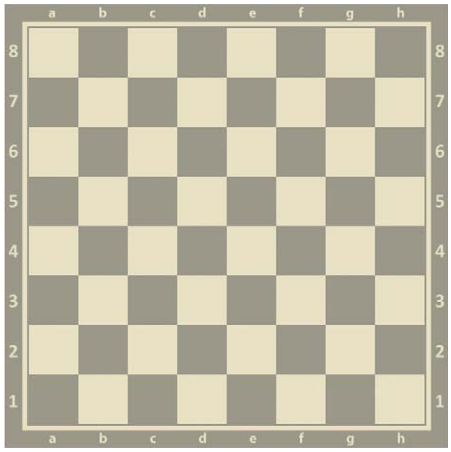

linia 1

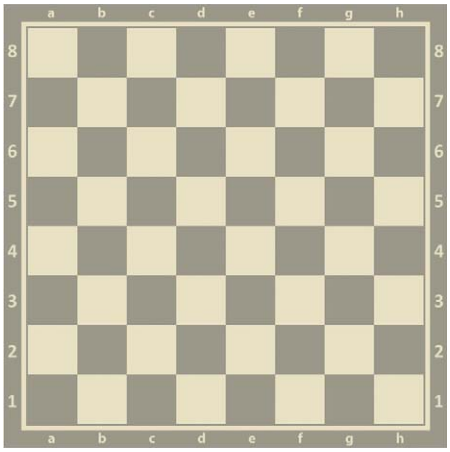

AUTORZY: Urszula Woźniak; (fot. szachownica) darsi/Shutterstock.com, (fot. szachy) valeriya_sh/Shutterstock.com

© Copyright by Wydawnictwa Szkolne i Pedagogiczne

Karta pracy nr 7

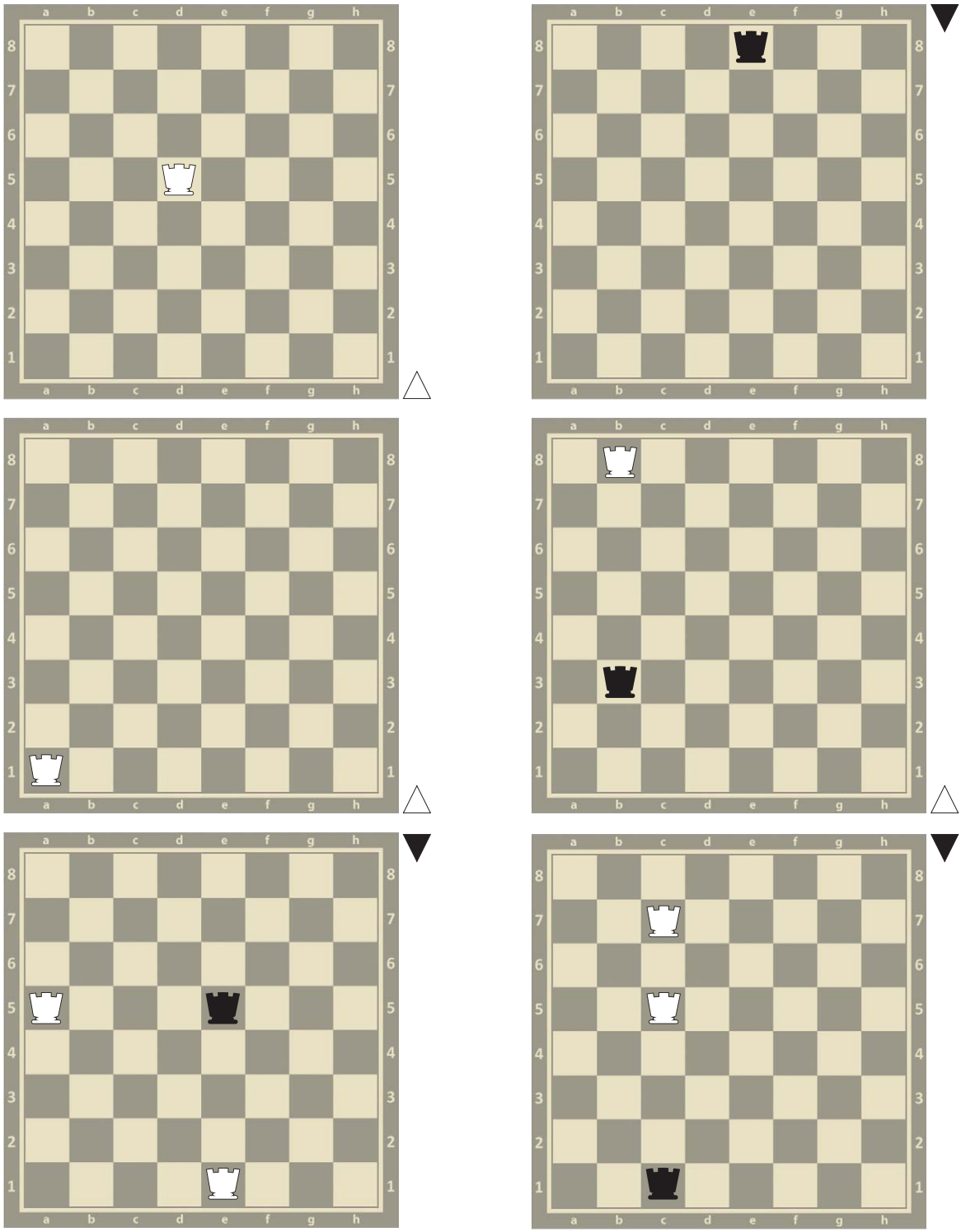

Zaznacz strzałkami na każdej szachownicy wszystkie możliwe ruchy jedną wieżą. Zwróć uwagę na to, która wieża ma wykonać ruch.

AUTORZY: Urszula Woźniak; (fot. szachownica) darsi/Shutterstock.com, (fot. szachy) valeriya_sh/Shutterstock.com

© Copyright by Wydawnictwa Szkolne i Pedagogiczne

Karta pracy nr 8

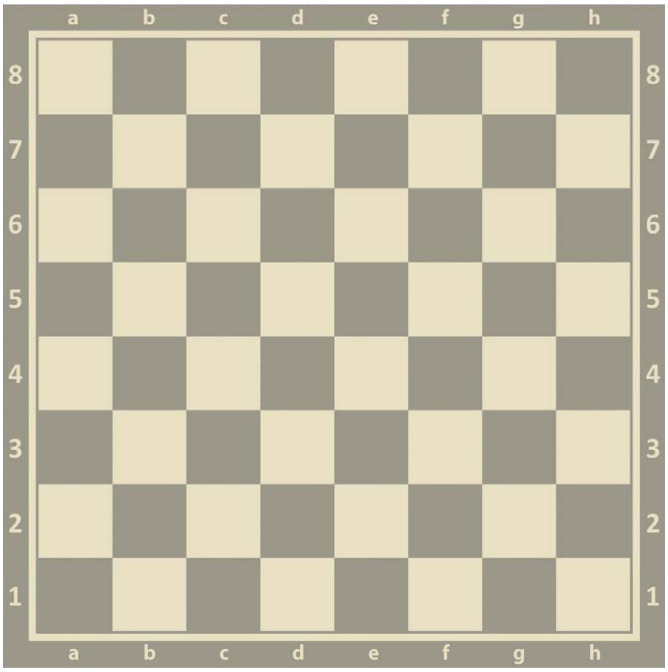

Narysuj ołówkiem, w jaki sposób przebiegają białe linie skośne.

AUTORZY: Urszula Woźniak; (fot. szachownica) darsi/Shutterstock.com, (fot. szachy) valeriya_sh/Shutterstock.com

© Copyright by Wydawnictwa Szkolne i Pedagogiczne

Karta pracy nr 9

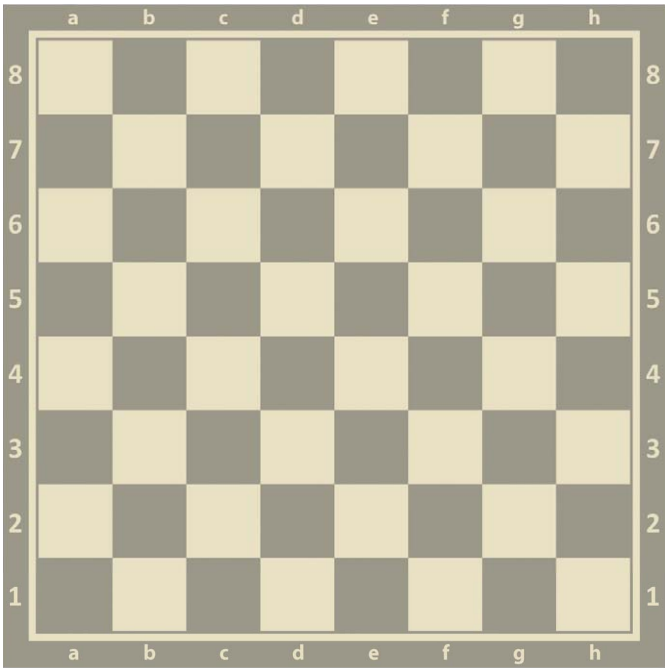

Narysuj ołówkiem, w jaki sposób przebiegają czarne linie skośne.

AUTORZY: Urszula Woźniak; (fot. szachownica) darsi/Shutterstock.com, (fot. szachy) valeriya_sh/Shutterstock.com

© Copyright by Wydawnictwa Szkolne i Pedagogiczne

Karta pracy nr 10

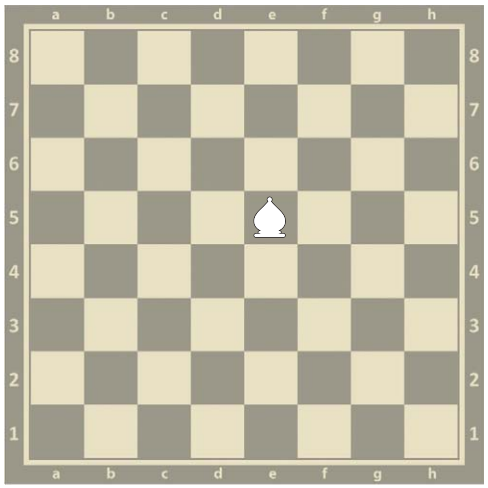

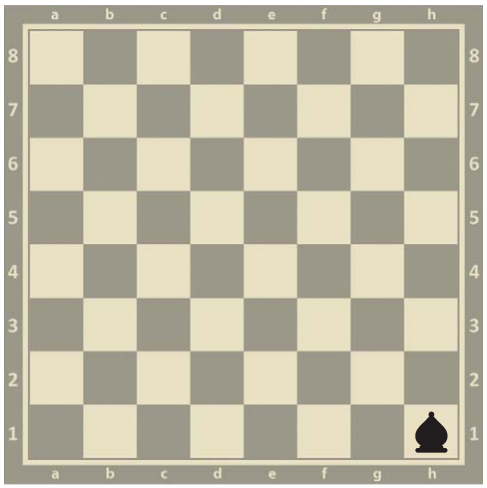

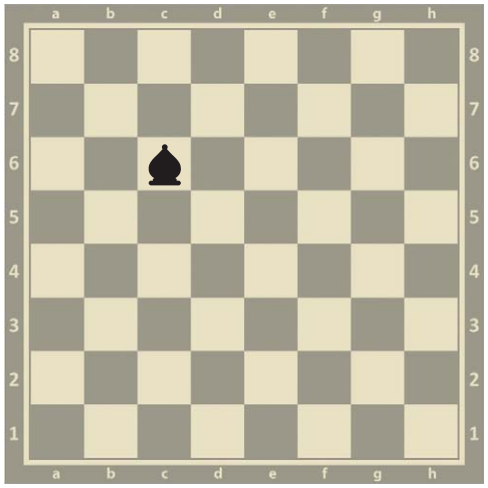

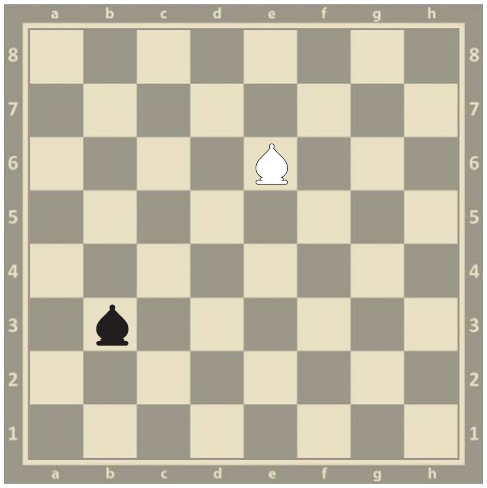

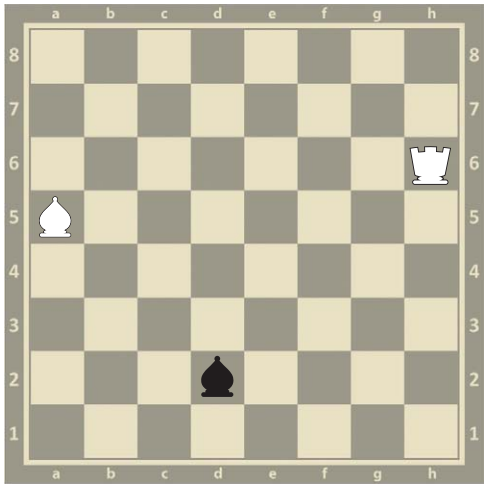

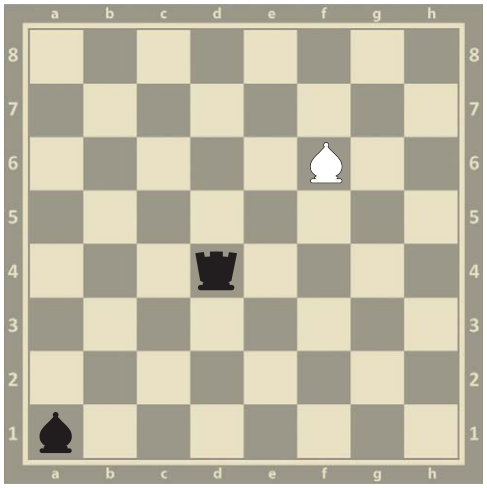

Zaznacz strzałkami na każdej szachownicy wszystkie możliwe ruchy jednym gońcem. Zwróć uwagę na to, który goniec ma wykonać ruch.

AUTORZY: Urszula Woźniak; (fot. szachownica) darsi/Shutterstock.com, (fot. szachy) valeriya_sh/Shutterstock.com

© Copyright by Wydawnictwa Szkolne i Pedagogiczne

Karta pracy nr 11

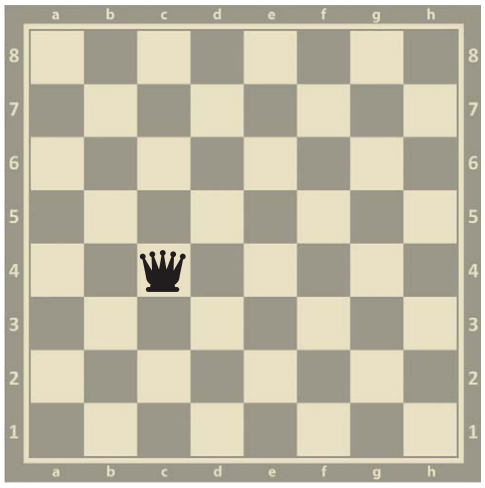

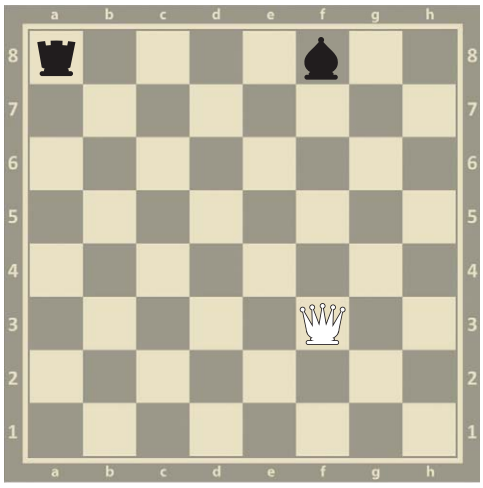

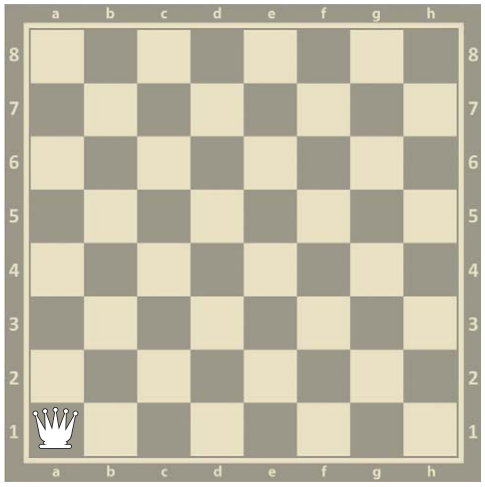

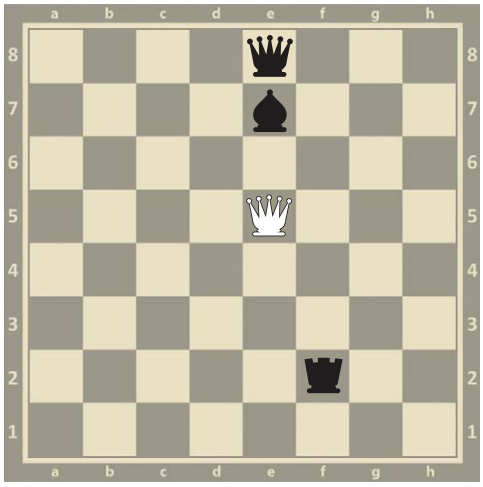

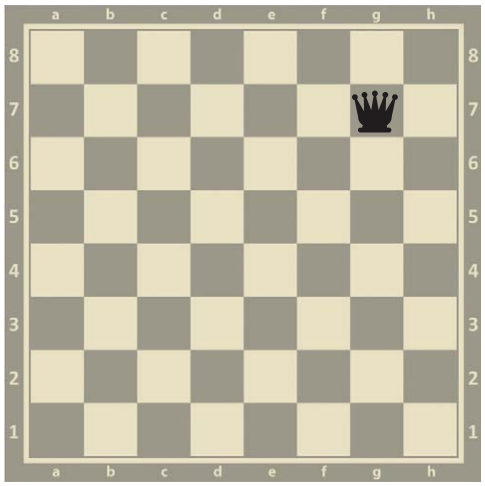

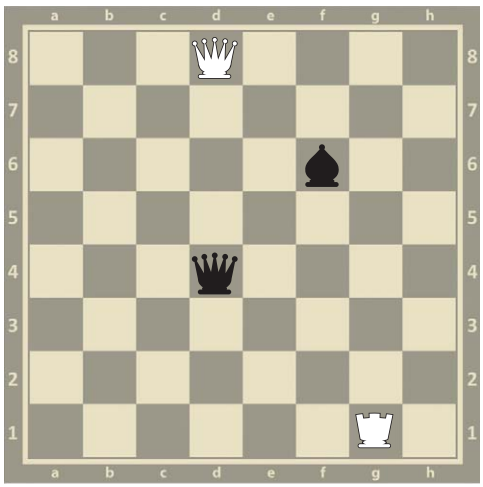

Zaznacz strzałkami na każdej szachownicy wszystkie możliwe ruchy jednym hetmanem. Zwróć uwagę na to, który hetman ma wykonać ruch.

AUTORZY: Urszula Woźniak; (fot. szachownica) darsi/Shutterstock.com, (fot. szachy) valeriya_sh/Shutterstock.com

© Copyright by Wydawnictwa Szkolne i Pedagogiczne

Karta pracy nr 12

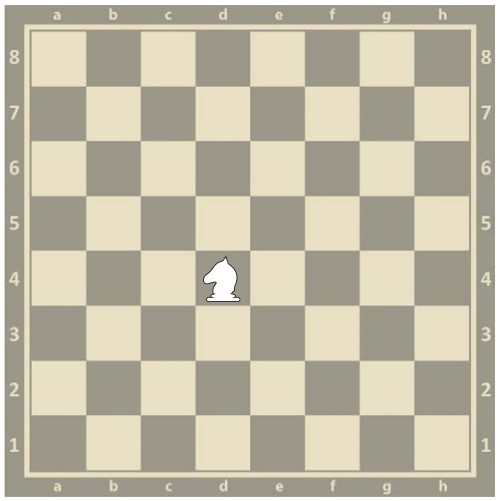

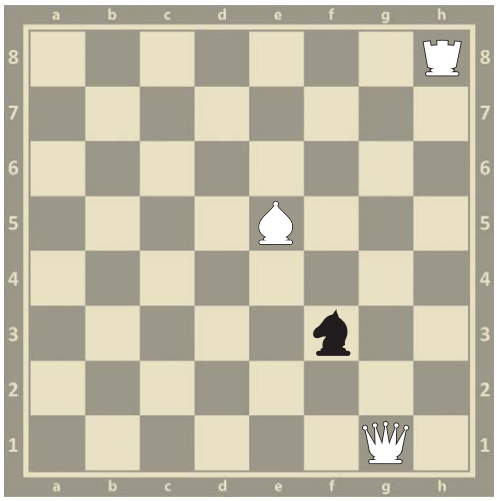

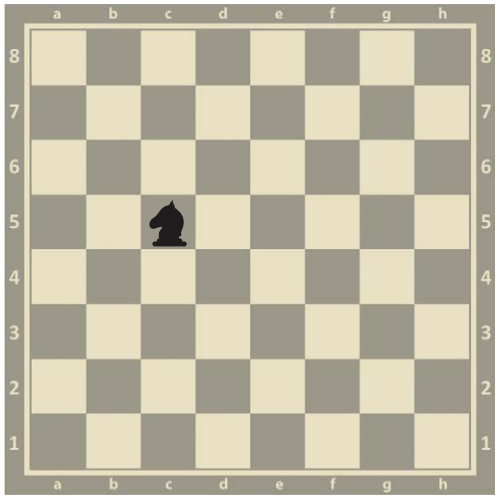

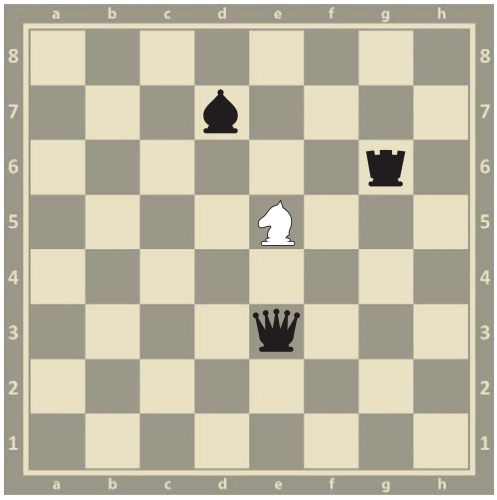

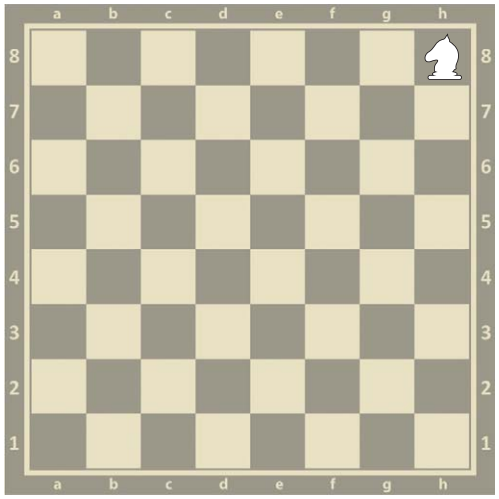

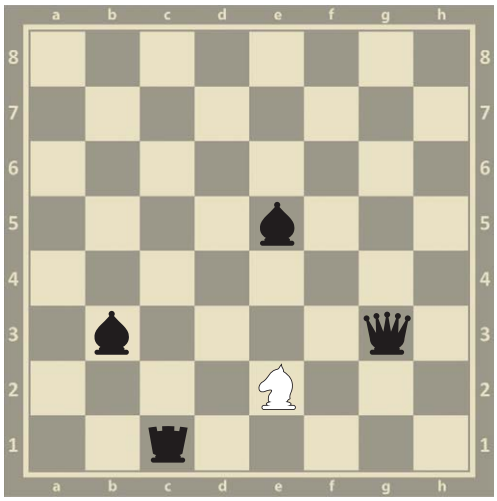

Zaznacz strzałkami na każdej szachownicy wszystkie możliwe ruchy skoczków.

AUTORZY: Urszula Woźniak; (fot. szachownica) darsi/Shutterstock.com, (fot. szachy) valeriya_sh/Shutterstock.com

© Copyright by Wydawnictwa Szkolne i Pedagogiczne

Karta pracy nr 13

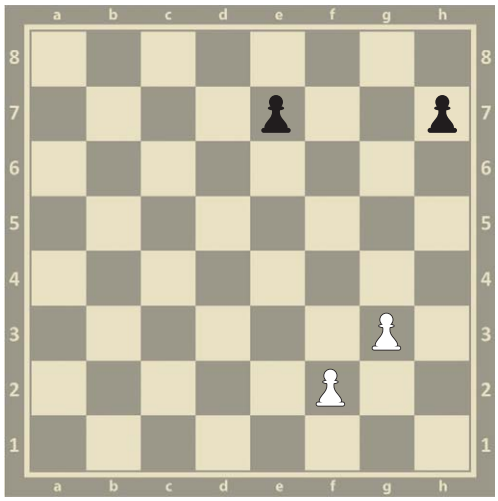

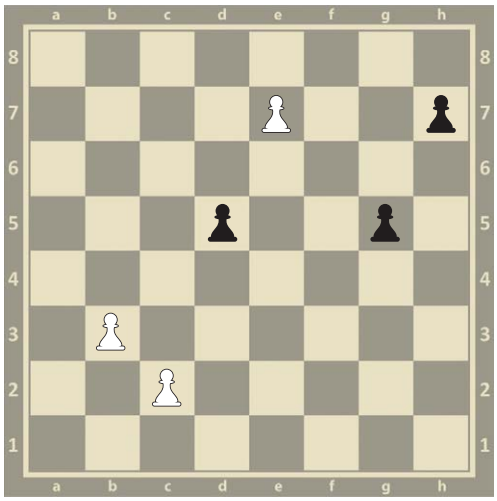

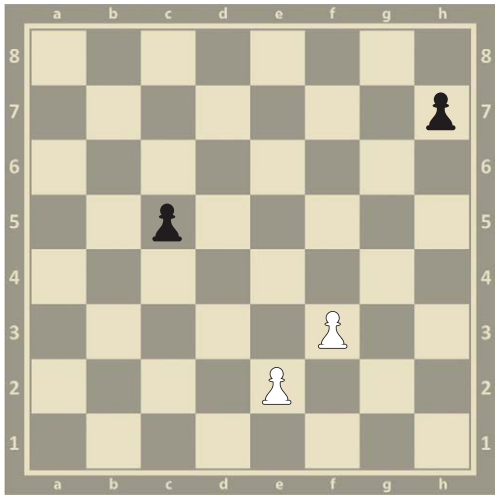

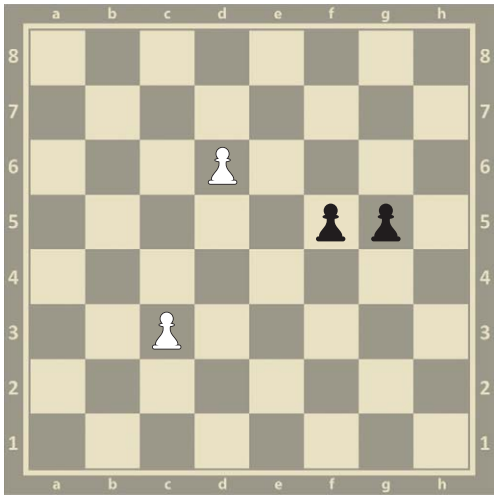

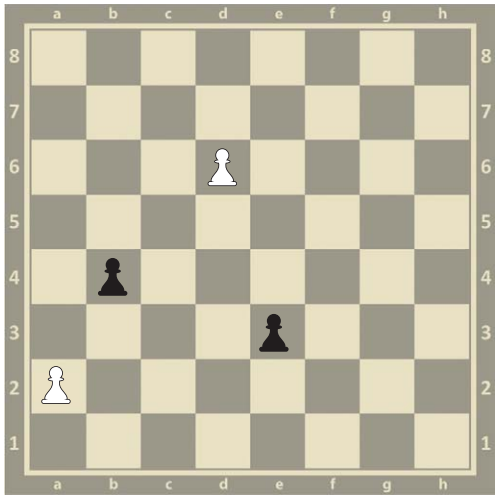

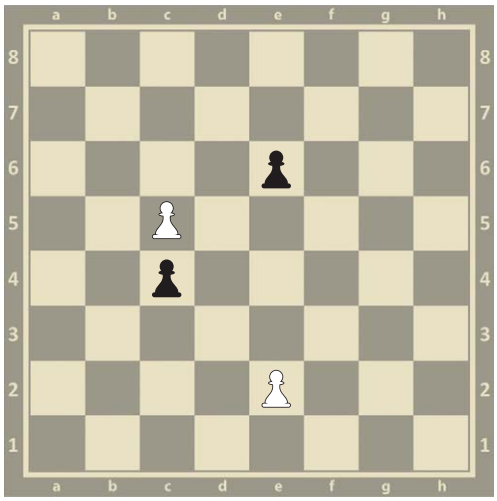

Zaznacz strzałkami na każdej szachownicy możliwe ruchy wszystkich białych i czarnych pionków.

AUTORZY: Urszula Woźniak; (fot. szachownica) darsi/Shutterstock.com, (fot. szachy) valeriya_sh/Shutterstock.com

© Copyright by Wydawnictwa Szkolne i Pedagogiczne

Karta pracy nr 14

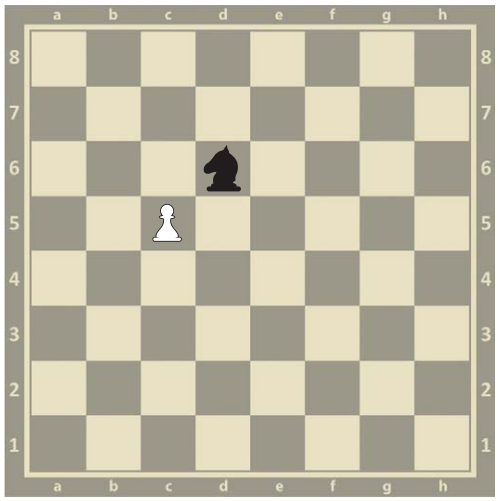

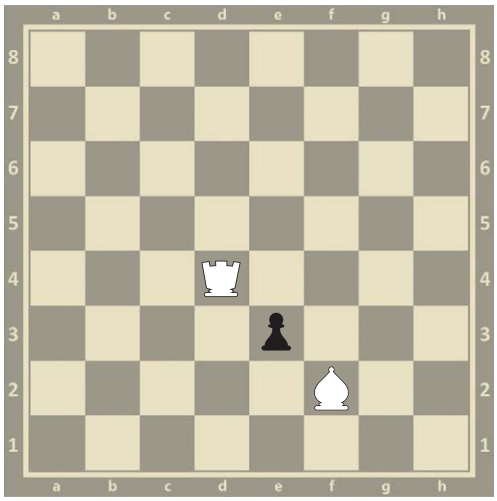

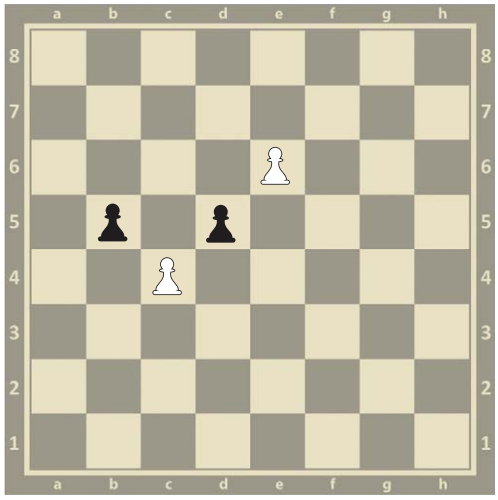

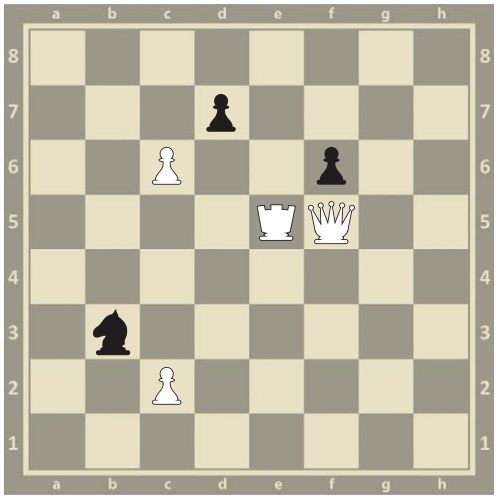

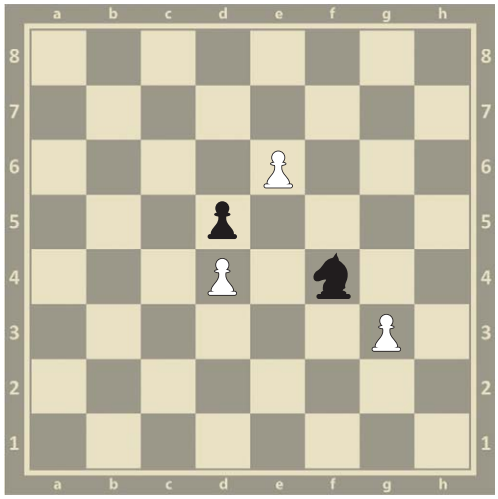

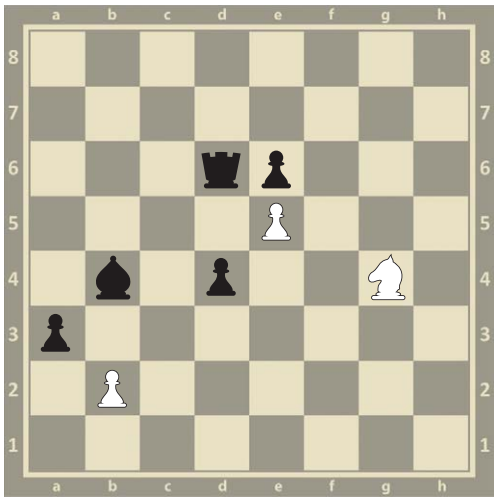

Zaznacz strzałkami na każdej szachownicy możliwe bicia wszystkimi białymi i czarnymi pionkami.

AUTORZY: Urszula Woźniak; (fot. szachownica) darsi/Shutterstock.com, (fot. szachy) valeriya_sh/Shutterstock.com

© Copyright by Wydawnictwa Szkolne i Pedagogiczne

Karta pracy nr 15

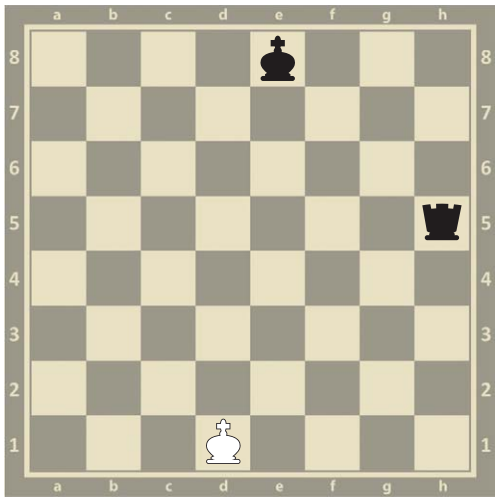

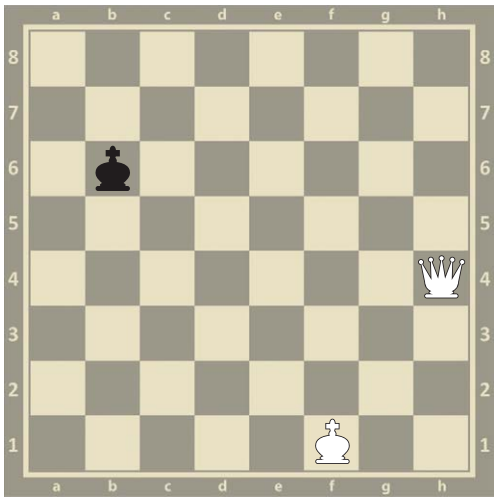

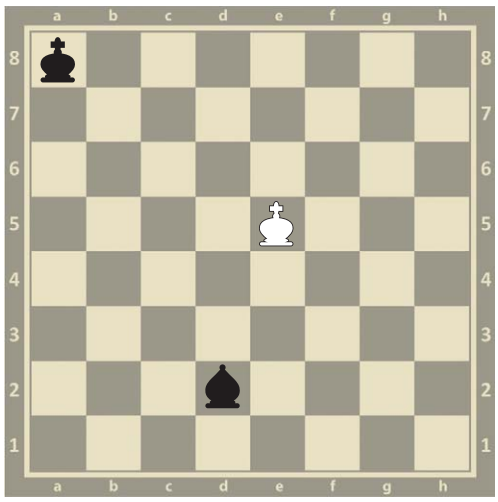

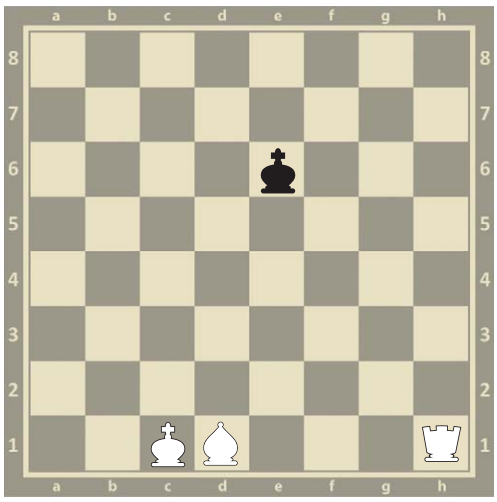

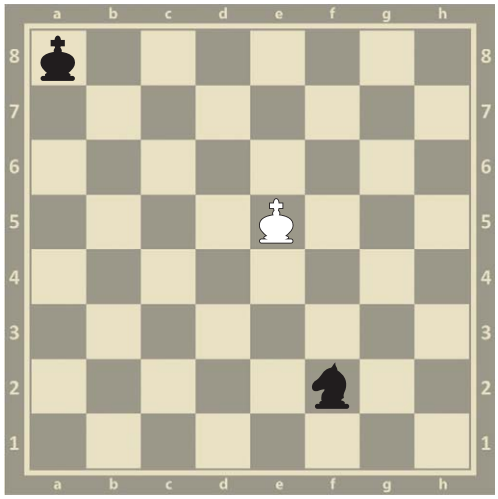

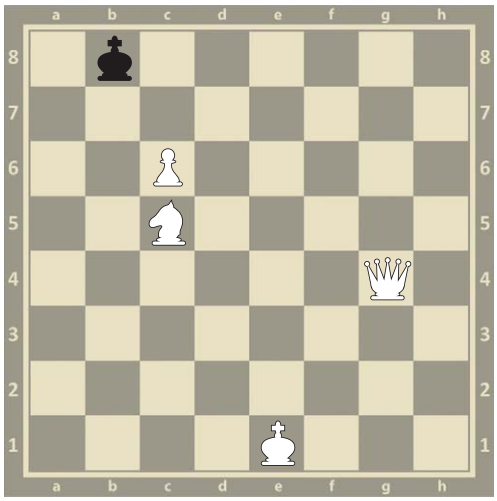

Zaznacz strzałkami na każdej szachownicy wszystkie możliwe szachy.

AUTORZY: Urszula Woźniak; (fot. szachownica) darsi/Shutterstock.com, (fot. szachy) valeriya_sh/Shutterstock.com

© Copyright by Wydawnictwa Szkolne i Pedagogiczne

Karta pracy nr 16

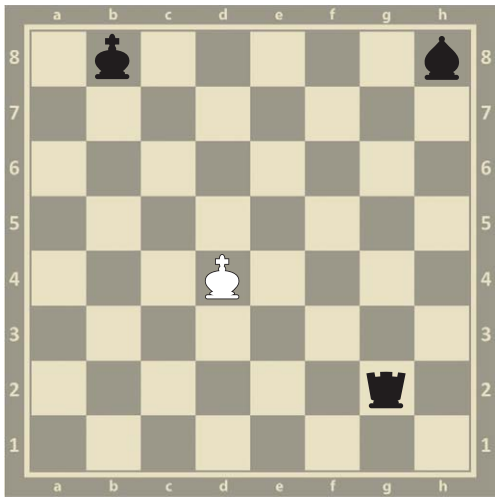

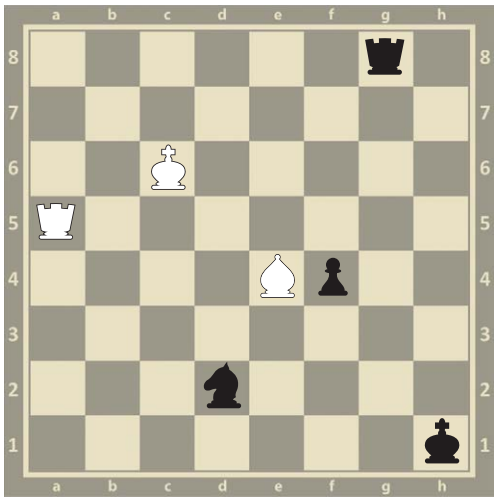

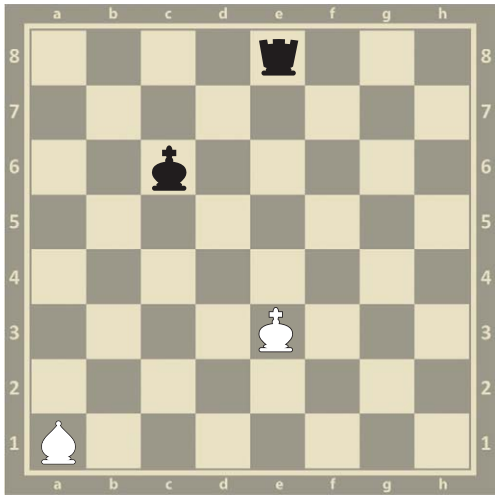

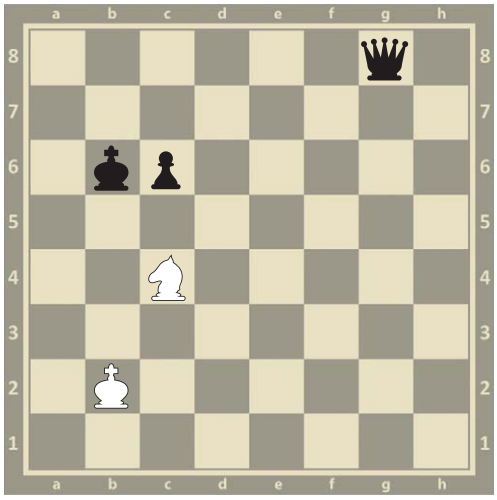

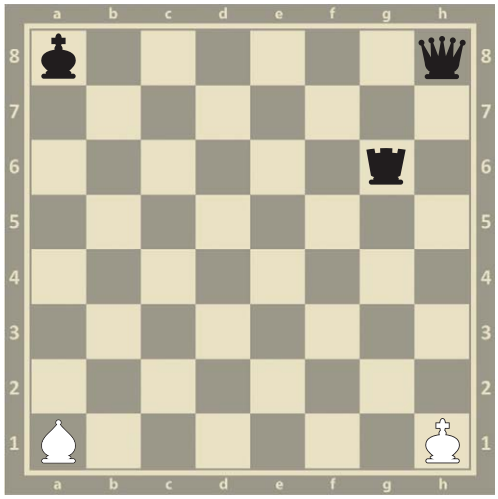

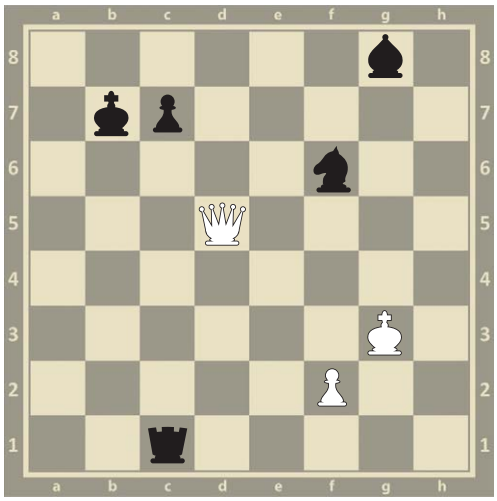

Zaznacz strzałkami na każdej szachownicy wszystkie możliwe sposoby obrony przed szachem.

AUTORZY: Urszula Woźniak; (fot. szachownica) darsi/Shutterstock.com, (fot. szachy) valeriya_sh/Shutterstock.com

© Copyright by Wydawnictwa Szkolne i Pedagogiczne

Karta pracy nr 17

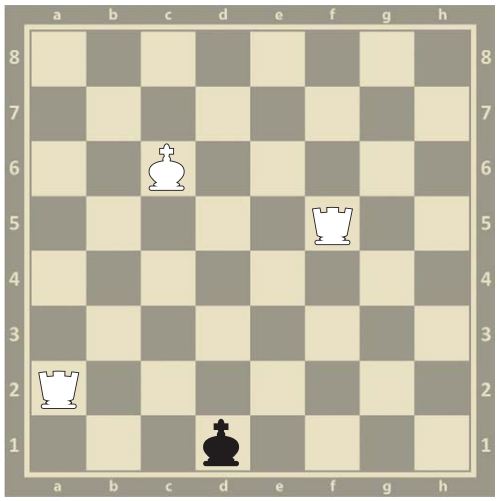

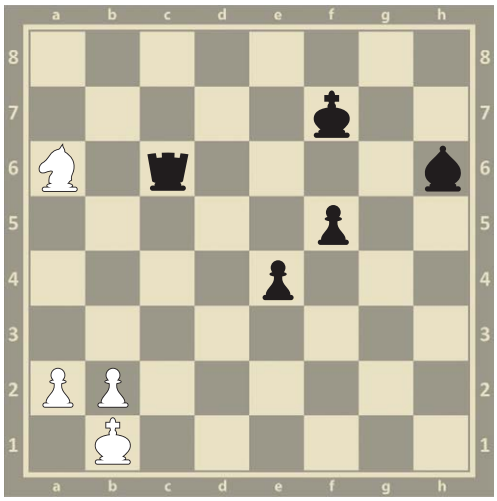

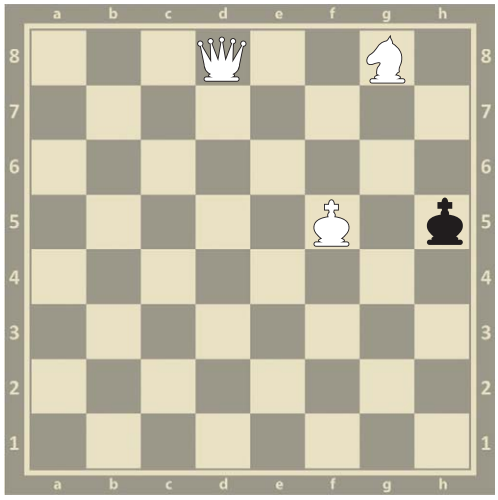

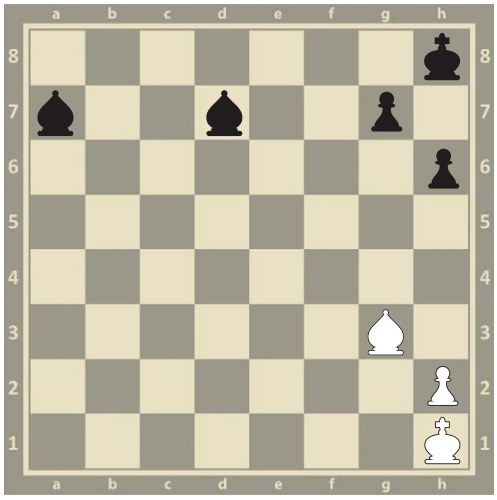

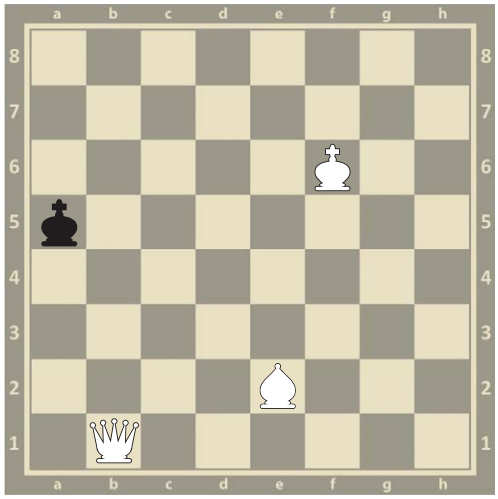

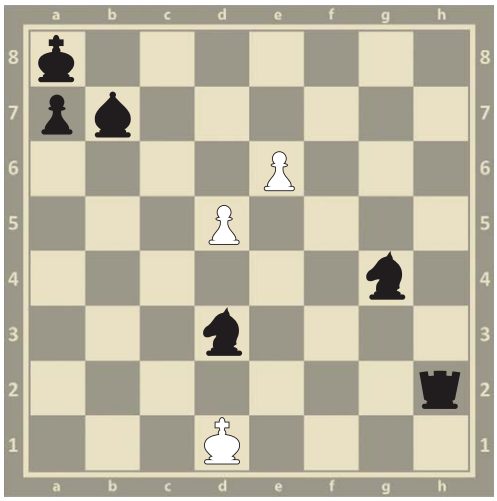

Zaznacz strzałką na każdej szachownicy mata w jednym ruchu.

AUTORZY: Urszula Woźniak; (fot. szachownica) darsi/Shutterstock.com, (fot. szachy) valeriya_sh/Shutterstock.com

© Copyright by Wydawnictwa Szkolne i Pedagogiczne

Karta pracy nr 18

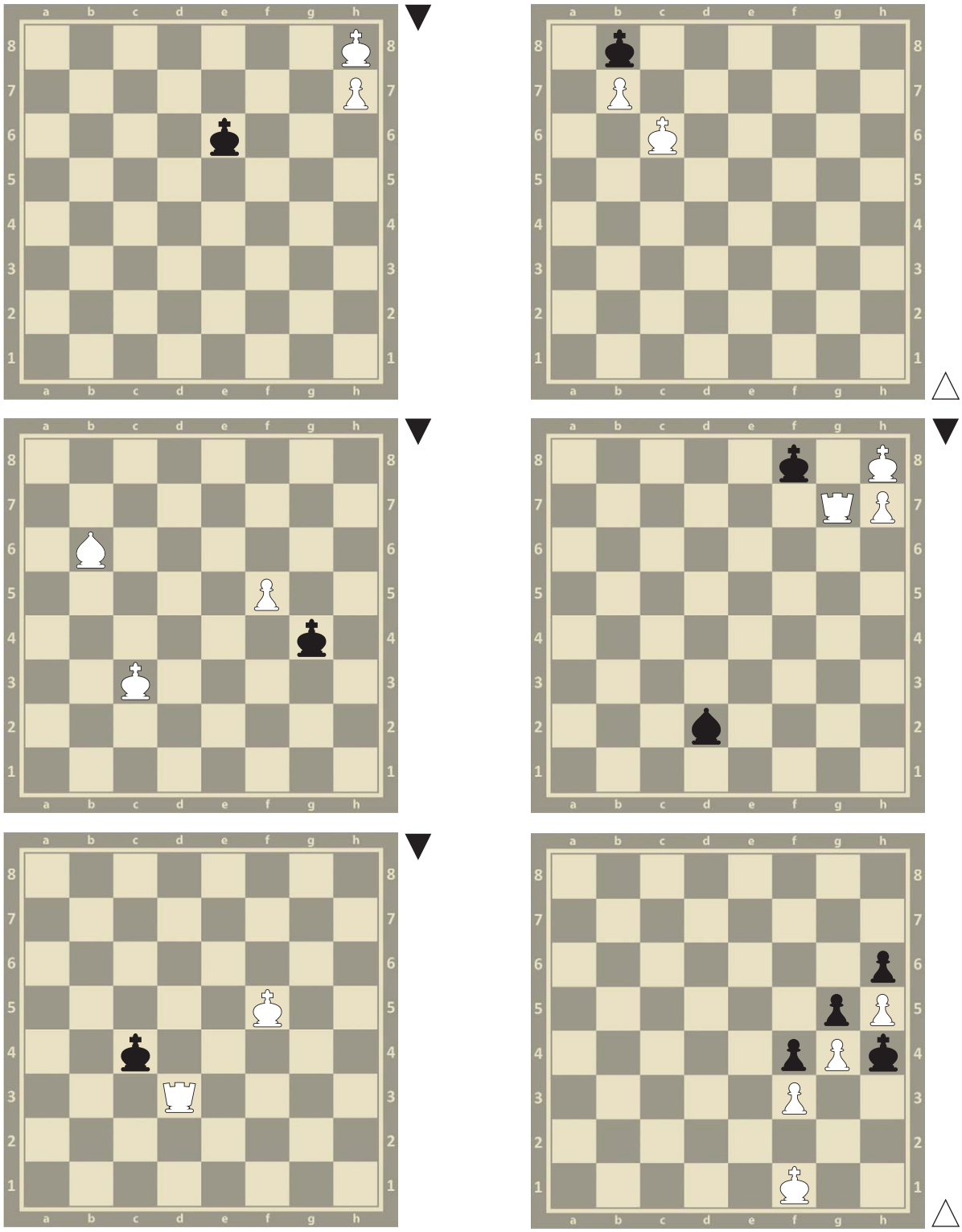

Zaznacz strzałką na każdej szachownicy ruch dający natychmiastowy remis.

AUTORZY: Urszula Woźniak; (fot. szachownica) darsi/Shutterstock.com, (fot. szachy) valeriya_sh/Shutterstock.com

© Copyright by Wydawnictwa Szkolne i Pedagogiczne